WJEC CBAC

GCE AS/A level

1202/01 **New AS**

GEOGRAPHY G2

CHANGING HUMAN ENVIRONMENTS

A.M. MONDAY, 12 January 2009

1½ hours

INSTRUCTIONS TO CANDIDATES

Answer **all three** questions.

Write your answers in the separate answer book provided.

Write your name, centre number and candidate number in the spaces at the top of the answer book.

INFORMATION FOR CANDIDATES

Each question carries **25** marks.

The number of marks is given in brackets at the end of each question or part-question.

You are reminded of the need for good English and orderly, clear presentation in your answers. Assessment will take into account the quality of written communication used in your answers.

THIS PAPER REQUIRES THAT YOU MAKE THE FULLEST POSSIBLE USE OF EXAMPLES IN SUPPORT OF YOUR ANSWERS. SKETCH-MAPS AND DIAGRAMS SHOULD BE INCLUDED WHERE RELEVANT.

G2 - CHANGING HUMAN ENVIRONMENTS

Answer all questions

Make the fullest possible use of examples in support of your answers.

Question 1

Figure 1 The Distribution of the Indian population within Greater London

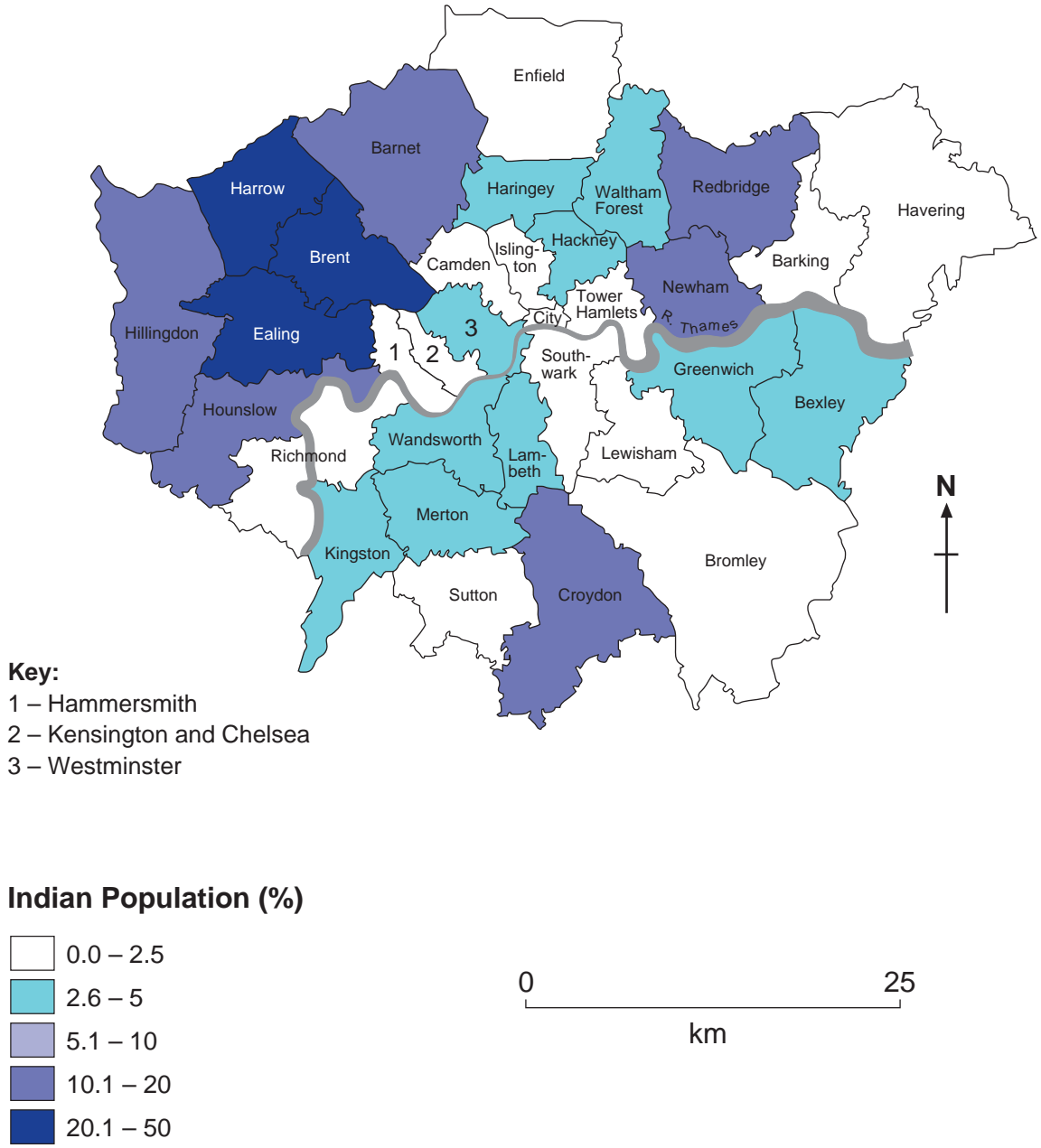

PMT

1. *(a)* Describe the distribution of the Indian population within Greater London shown in **Figure 1**. [5]

(b) Explain some of the causes of changes in the gender structure of countries. [10]

(c) Outline the issues created by an ageing society. [10]

Question 2

Perceptions of rural life

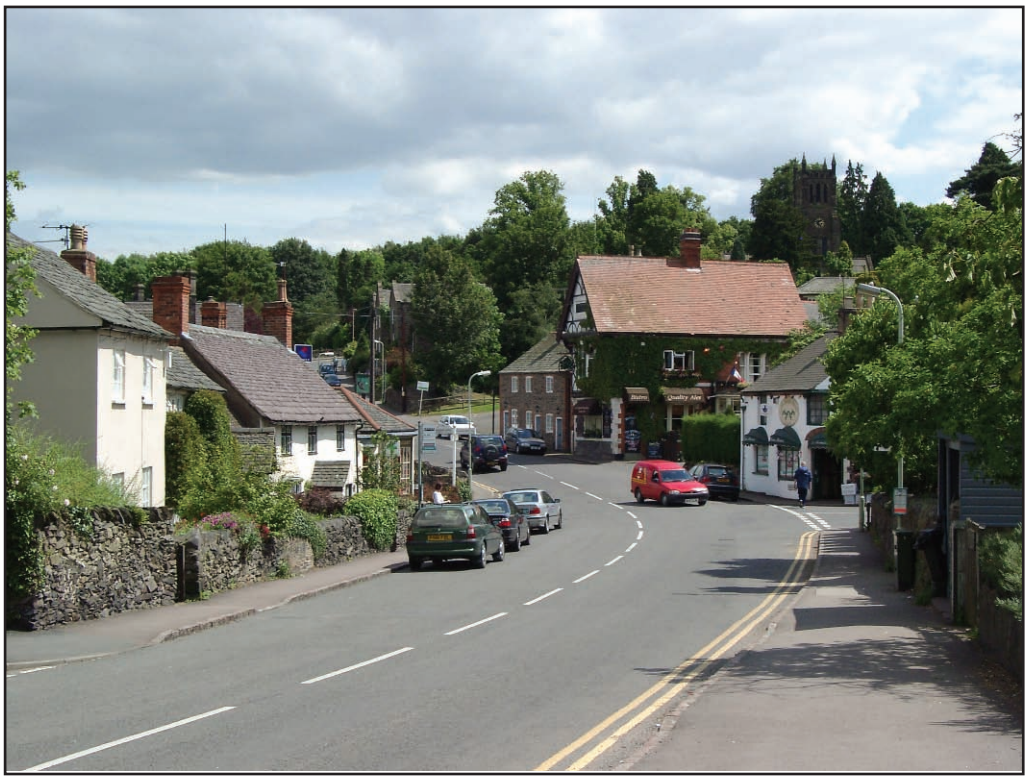

Figure 2a

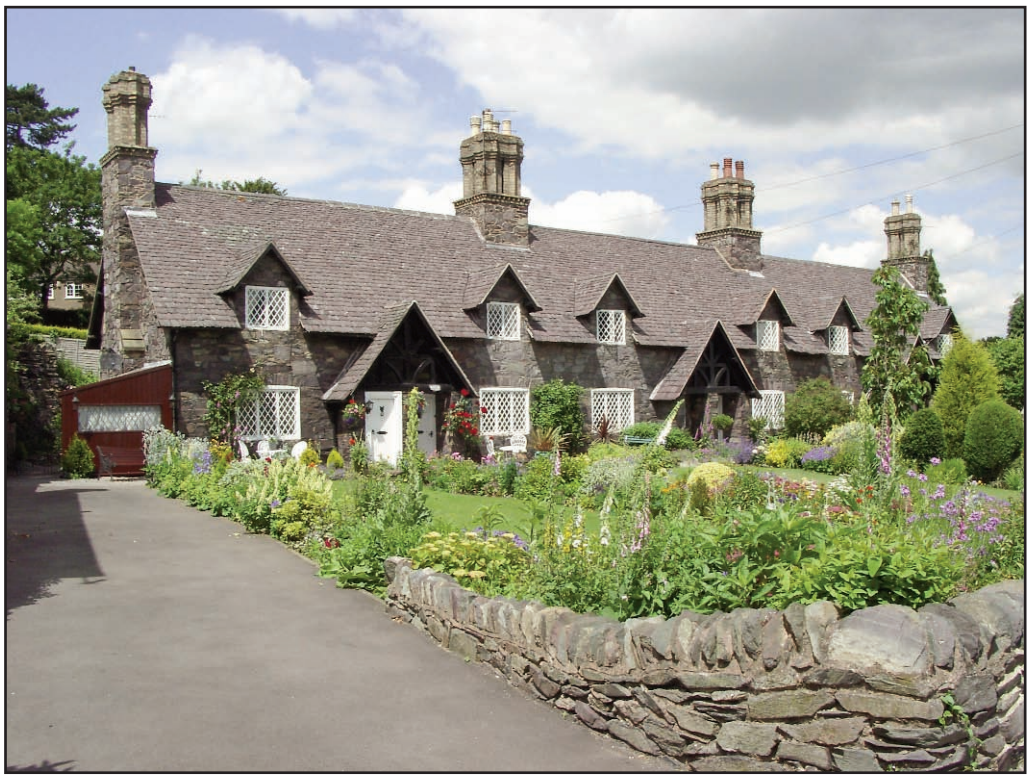

Figure 2b

PMT

2. *(a)* Use **Figures 2a** and **2b** to suggest why perceptions of rural life are powerful pull factors in counterurbanisation. [5]

(b) Describe recent changes in the rural-urban fringe. [10]

(c) Evaluate the success of an inner city regeneration scheme. [10]

Question 3

Figure 3 Survey points along shopping streets in a Central Business District

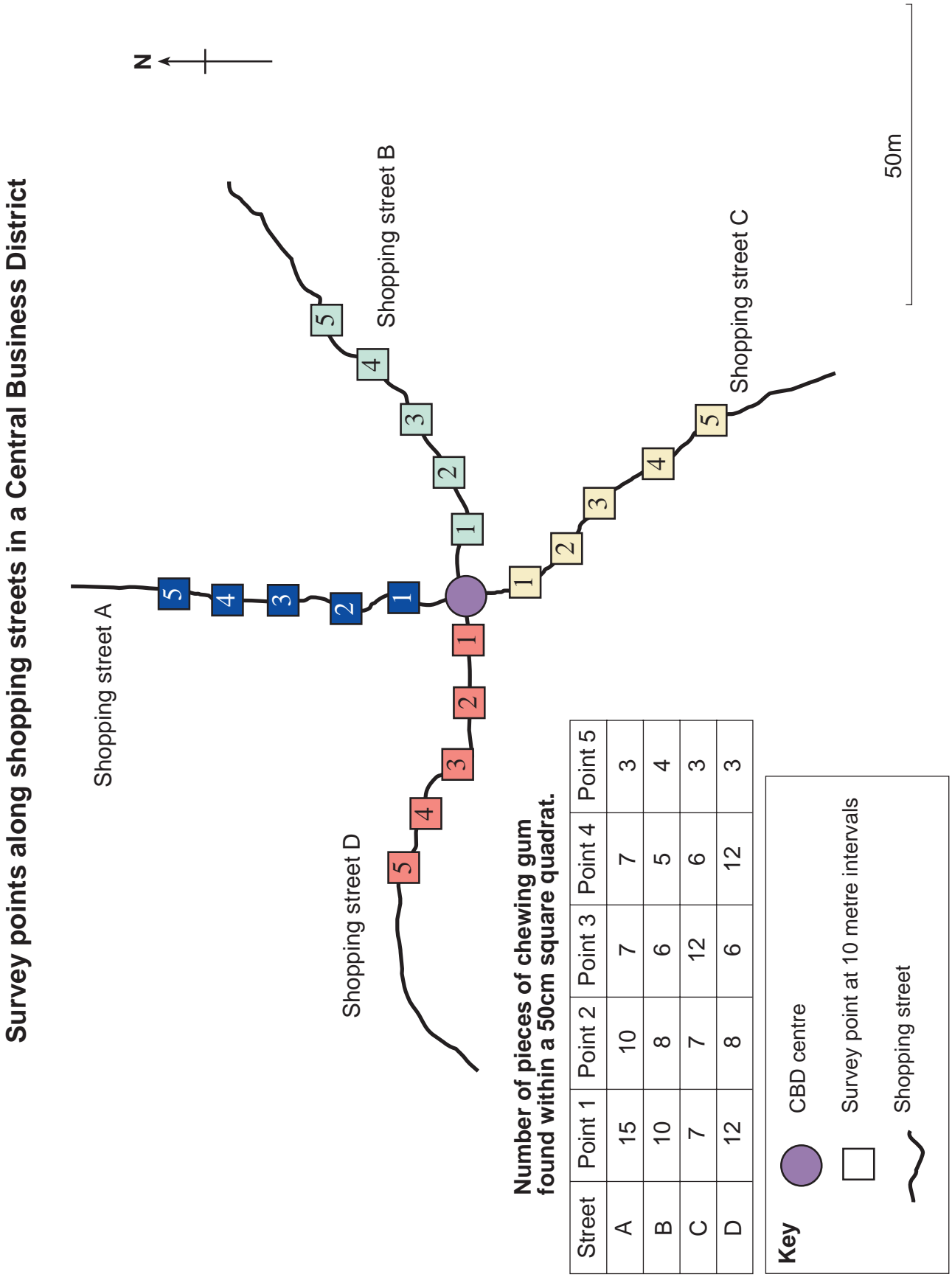

Number of pieces of chewing gum found within a 50cm square quadrat.

Street	Point 1	Point 2	Point 3	Point 4	Point 5
A	15	10	7	7	3
B	10	8	6	5	4
C	7	7	12	6	3
D	12	8	6	12	3

PMT

3. Litter management helps to maintain a vibrant retailing experience within the Central Business District (CBD). **Figure 3** shows the location and results of a survey of discarded chewing gum along four shopping streets in a Central Business District.

(a) Describe the relationships between the number of pieces of chewing gum recorded and the distance from the centre of the CBD. [7]

(b) Suggest and justify **two** other methods of obtaining information for a fuller investigation of litter within this CBD. [8]

(c) Outline the planning stages of an investigation that you have undertaken into a changing human environment. [10]

You should state clearly the question that you have investigated.